Tide Pool Sand Sorting

Learn how the carbon cycle works in an ecosystem

Look at Your Sand Sample With Petri & Meeka Microscope

Use your identification guide to help you identify interesting particles that you find in your sand. What did you find, and where does that organism fit in the carbon cycle?

Draw what you found

Name: _____

Is it a producer or a consumer?_____

Describe where this organism fits into the food chain: _____

_____

_____

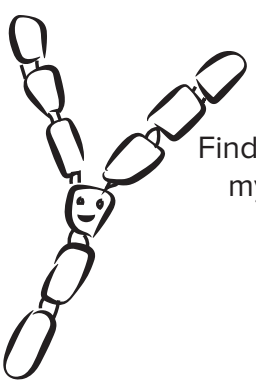

Find me and all my friends!

Segmented Algae

Copyright STEMTaught MMXX

Draw what you found

Name: _____

Is it a producer or a consumer?_____

Describe where this organism fits into the food chain: _____

_____

_____

Draw what you found

Name: _____

Is it a producer or a consumer?_____

Describe where this organism fits into the food chain: _____

_____

_____